Marks 6

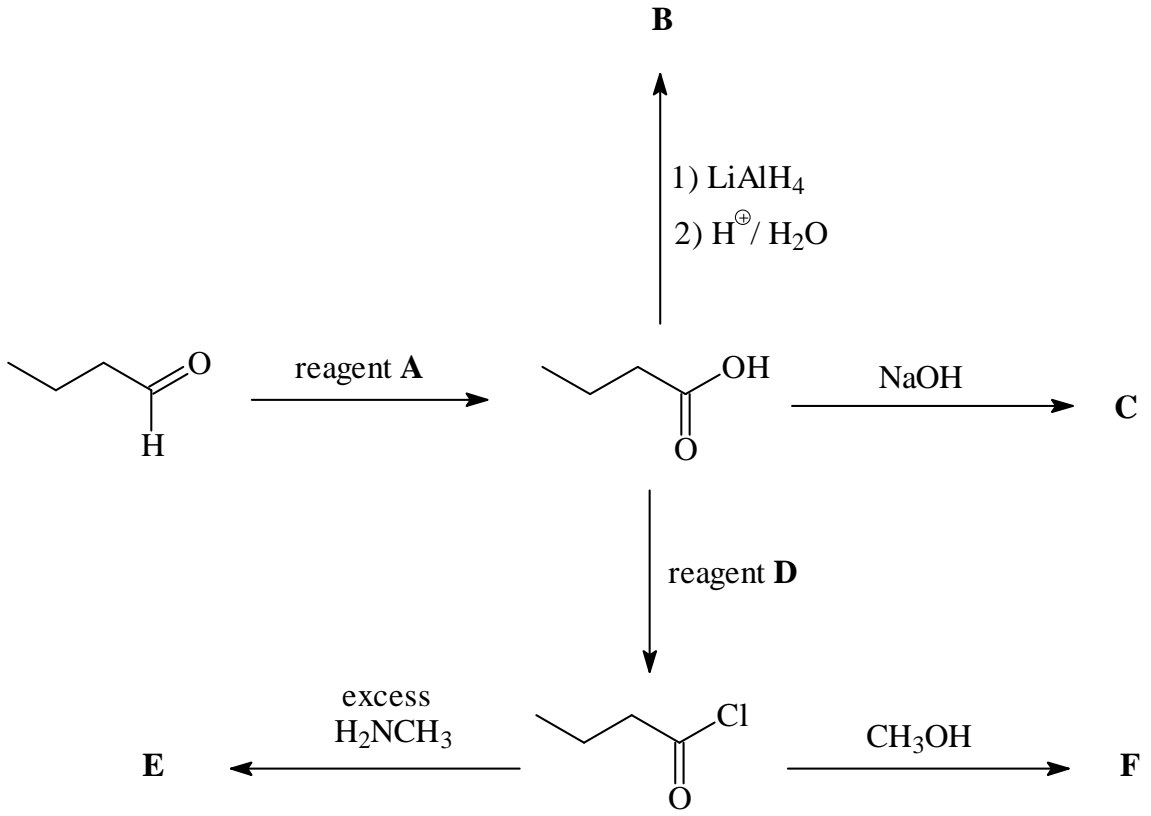

- Consider the following reaction sequence.

Give the reagents **A** and **D** and draw the structures of the major organic products, **B**, **C**, **E** and **F**, formed in these reactions.

A $Cr_2O_7^{2-}$ / H^+	**D** $SOCl_2$
B 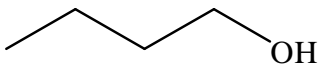	**E** 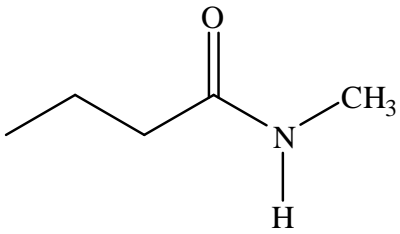
C 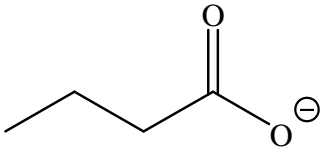	**F** 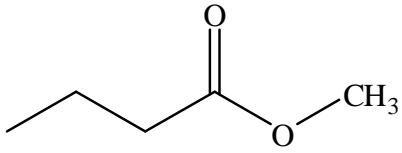