- Draw the structure of the organic product(s) formed when each of the following compounds is treated with 4 M sodium hydroxide. The first two reactions proceed at room temperature; the last one requires heating.

Marks 4

Compound	Organic Product(s)
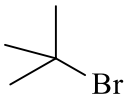	
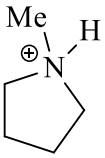	
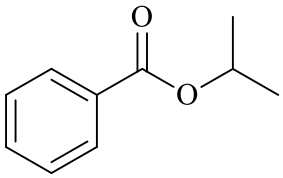	

THE REMAINDER OF THIS PAGE IS FOR ROUGH WORKING ONLY.